Ladybird Doubles

Write the number sentence for each ladybird double.

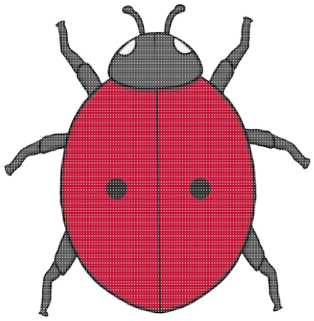

1 + 1 = _____

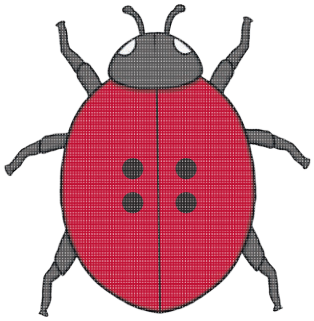

2 + 2 = _____

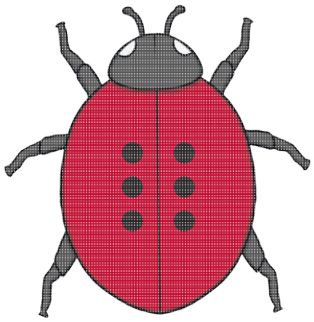

3 + 3 = _____

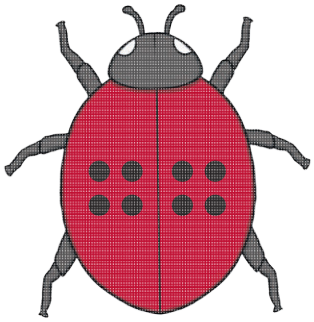

4 + 4 = _____

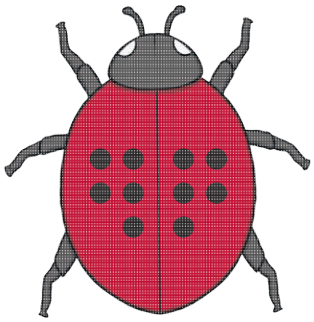

5 + 5 = _____

Ladybird Doubles

Write the number sentence for each ladybird double.

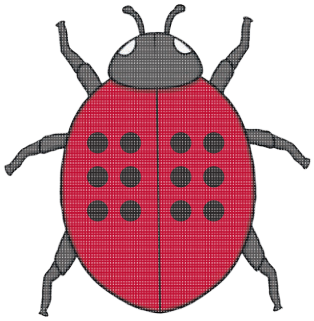

6 + 6 = _____

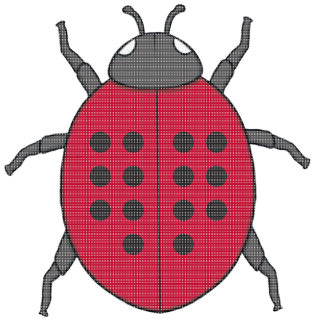

7 + 7 = _____

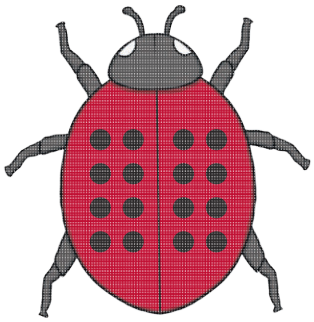

8 + 8 = _____

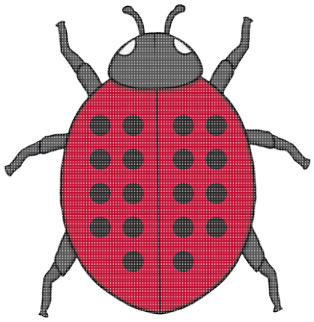

9 + 9 = _____

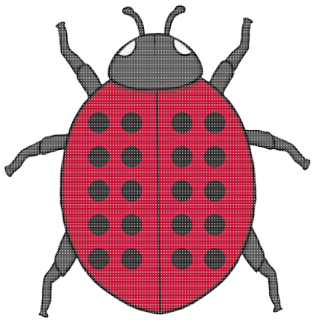

+ 10 = _____

Dice Doubles

Write the number sentence for each dice double.

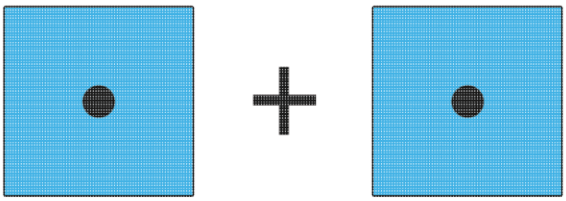

1 + 1 = _____

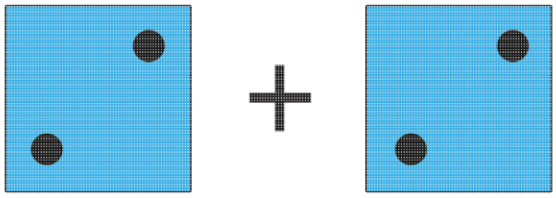

2 + 2 = _____

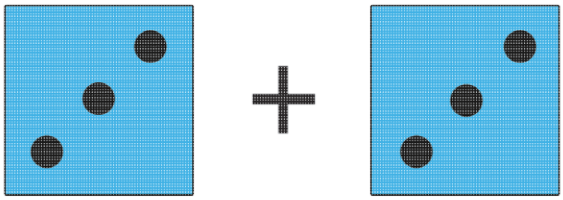

3 + 3 = _____

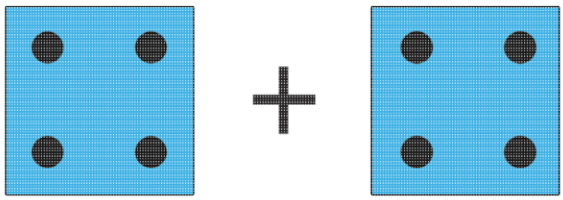

4 + 4 = _____

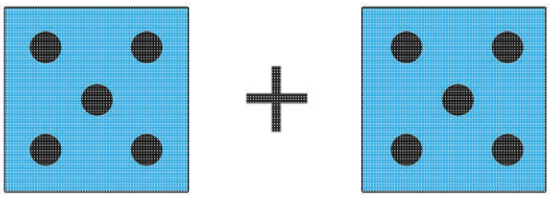

5 + 5 = _____

Dice Doubles

Write the number sentence for each dice double.

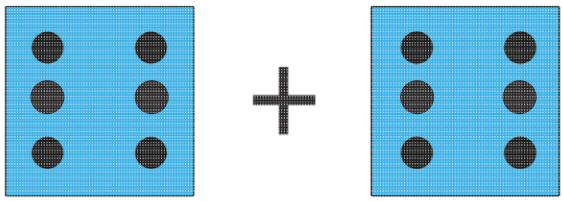

6 + 6 = _____

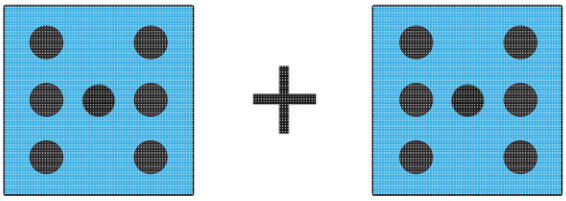

7 + 7 = _____

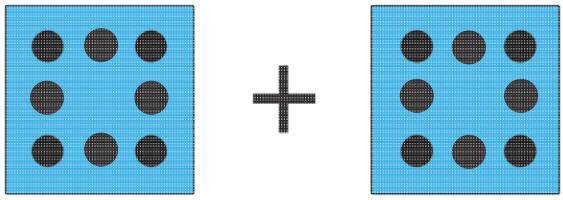

8 + 8 = _____

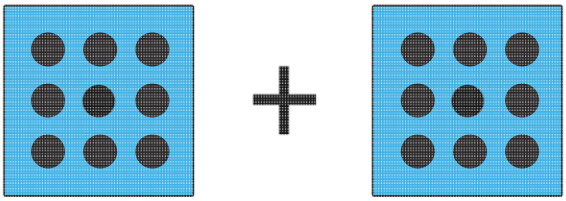

9 + 9 = _____

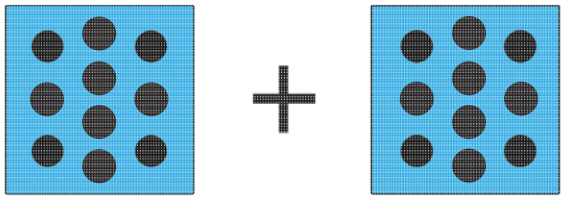

10 + 10 = ____

Butterfly Doubles

Write the number sentence for each butterfly double.

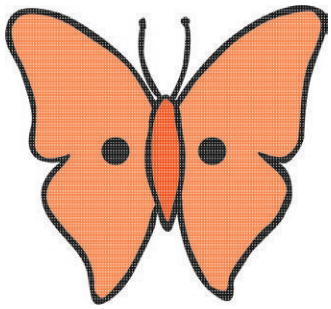

1 + 1 = _____

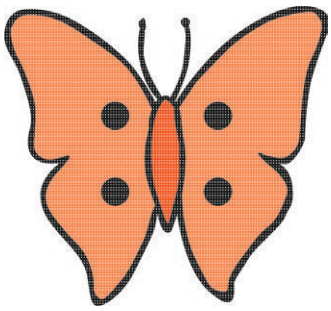

2 + 2 = _____

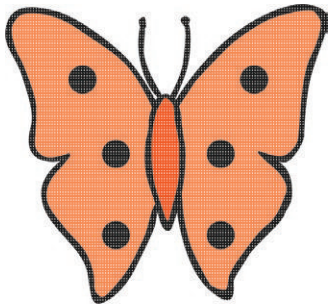

3 + 3 = _____

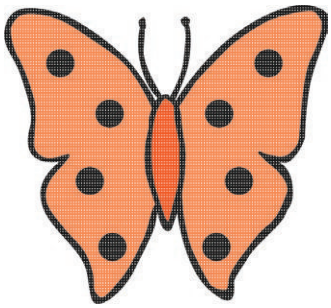

4 + 4 = _____

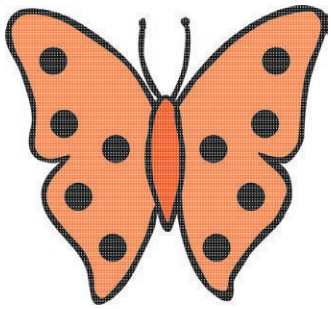

5 + 5 = _____

Butterfly Doubles

Write the number sentence for each butterfly double.

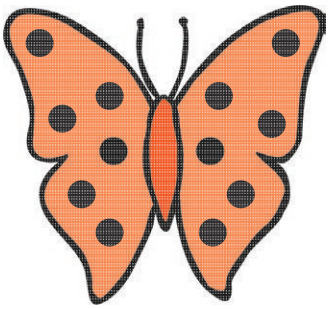

6 + 6 = _____

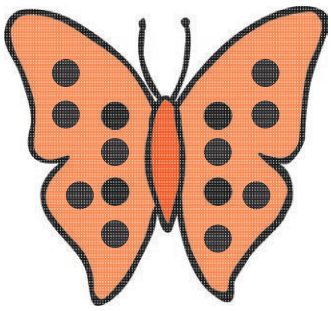

7 + 7 = _____

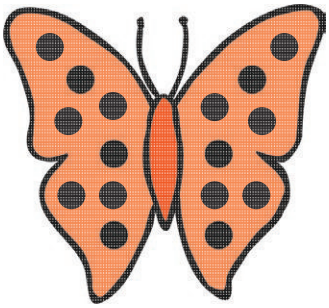

8 + 8 = _____

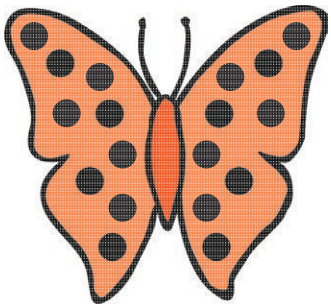

9 + 9 = _____

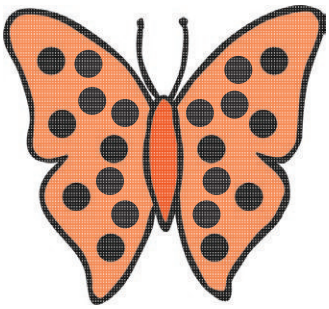

10 + 10 = ____

Number Shape Doubles

Write the number sentence for each number shape double.

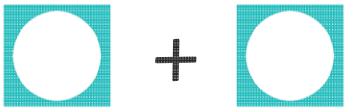

1 + 1 = _____

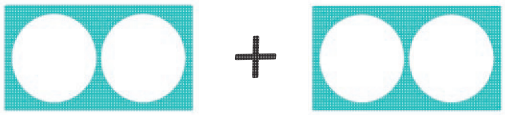

2 + 2 = _____

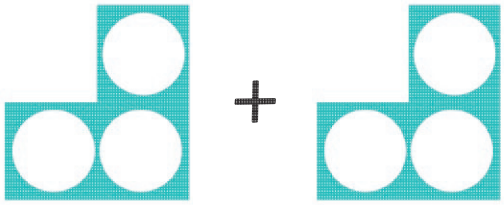

3 + 3 = _____

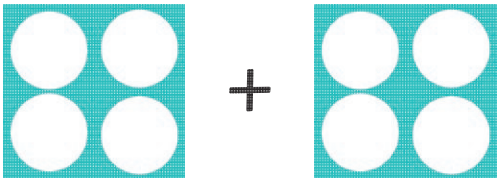

4 + 4 = _____

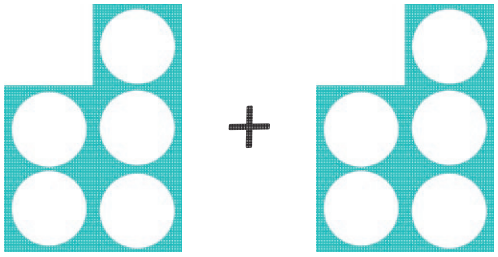

5 + 5 = _____

Number Shape Doubles

Write the number sentence for each number shape double.

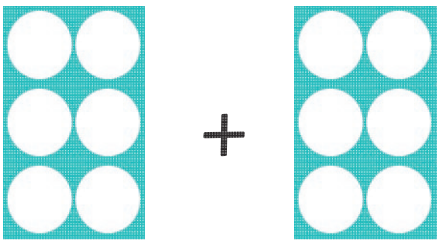

6 + 6 = _____

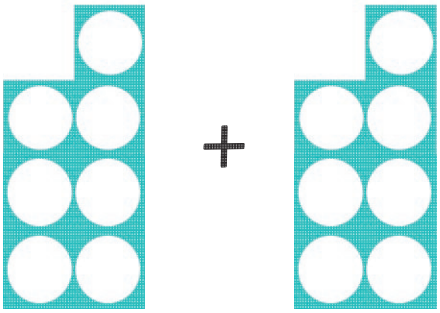

7 + 7 = _____

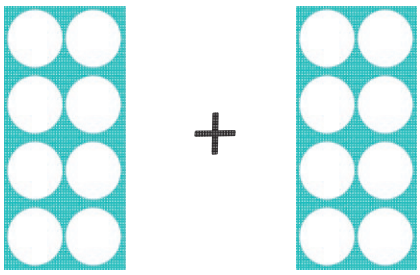

8 + 8 = _____

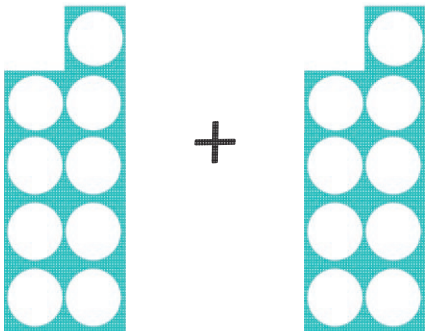

9 + 9 = _____

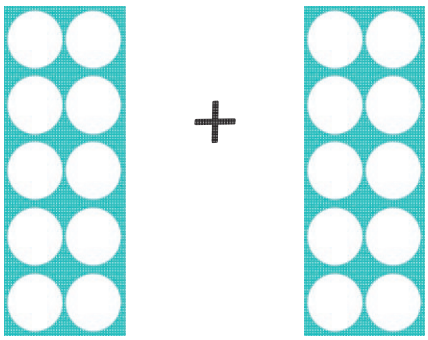

10 + 10 = ____

Making Doubles

Adult Guidance with Question Prompts

Children use objects and images to double quantities. They complete addition calculations and stem sentences. In this activity, children identify which picture shows a double.

They then use counters to double quantities and accompany these with stem sentences and calculations. Children move on to use counters to investigate doubles of their own and record number sentences to match them.

What does 'double' mean? What would it look like?
Do the bananas/pears/tomatoes show doubles?
How do you know?
Do there need to be the same amount in each group?
Does it matter if they are arranged in the same way?

How can you use counters or cubes to help you?
Do you know any number facts that would help?
Can you finish the sentences and calculations and then read them out loud?

Have you noticed a number pattern on this page?
What could come next? Can you explain why?

Can you use cubes or counters to show more doubles?

Making Doubles

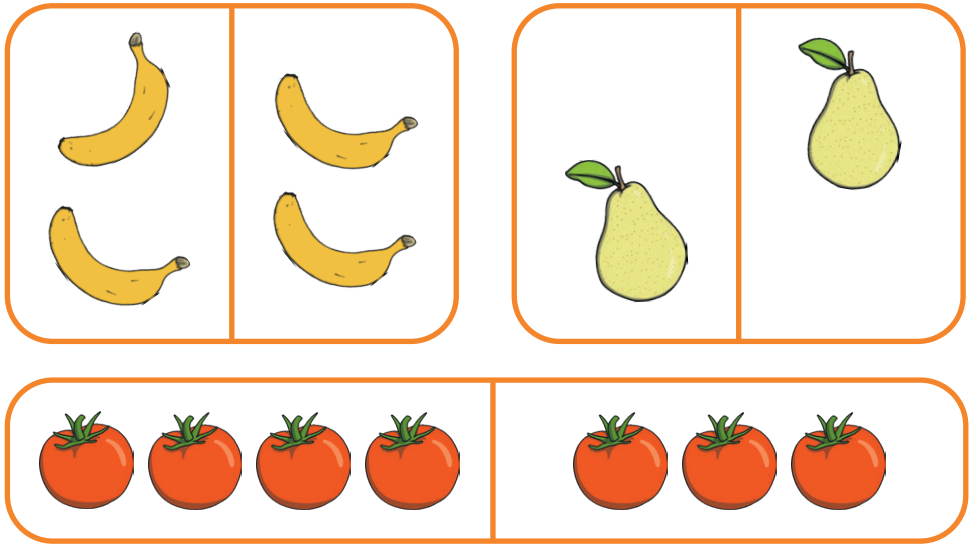

Which are doubles?

Use counters to make doubles.

Double 4 is ☐

5 + 5 = ☐

Double 6 is ☐

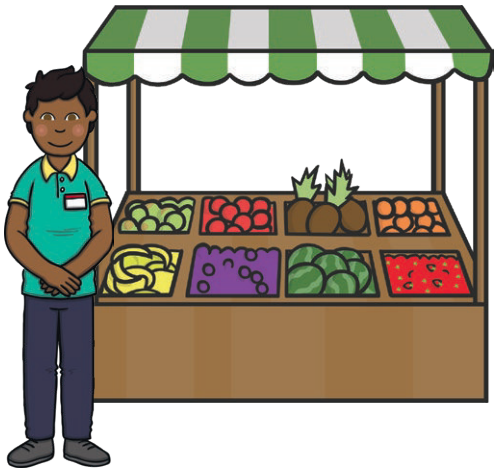

What is next?

twinkl.com

Making Doubles

Adult Guidance with Question Prompts

Children use objects and images to double quantities. They complete addition calculations and stem sentences. In this activity, children match a picture of a double with the correct calculation. They use what they know about doubles to look at misconceptions. They then find doubles with dice. Children would benefit from using counters or cubes for their working out.

Can you use stem sentences to describe the doubles?

'Double _ is _.'

Which calculation matches the picture? How do you know?

Can you count the bananas/cherries in the first picture? Does the next picture show double the amount?

How do you know?

How many different doubles is it possible to roll?

How can you check that you have found them all?

What's the smallest/greatest total you could find?

Can you explain your reasoning?

Making Doubles

Circle the matching calculation.

8 + 8 = ☐

Double 9 is ☐

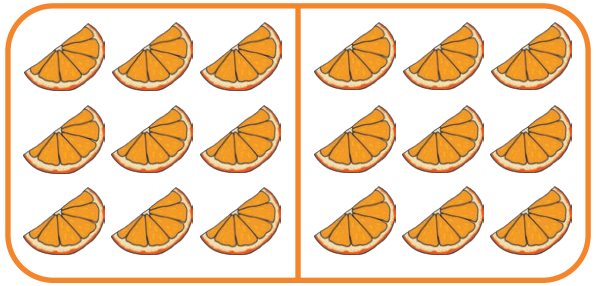

Are the doubles right? Tick or cross.

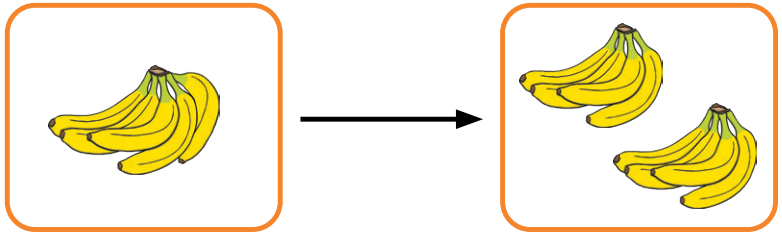

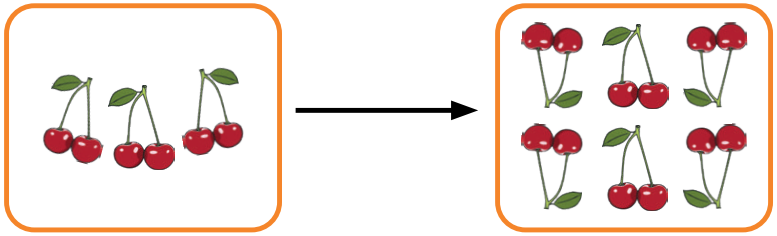

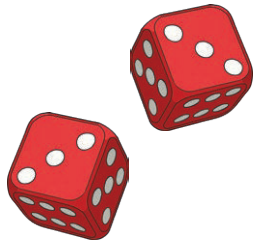

Roll 2 dice.

How many doubles can you make?

twinkl.com

Making Doubles

Adult Guidance with Question Prompts

Children use objects and images to double quantities. They complete addition calculations and stem sentences. In this activity, children choose the sentences or calculations that match the picture. They then double numbers in a sequence and describe the patterns that helped them, using the pattern to then find the next doubles in the sequence.

Children would benefit from using counters or cubes to help them solve these questions.

How many cubes are there?

How many cubes would you double to make 12? Can you show me? Which statements does this match? ('6 + 6' and 'It is double 6.')

Does 12 + 12 match the picture? Why not?

What would you double to make 12? Does this match the picture? Why not?

Can you continue the number doubles sequence?

What is double 2? (3, 4, 5?) How can you work it out?

Which patterns will help you? What do you notice?

Can you use the pattern to find the next answer?

Making Doubles

Tick the sentences that match the picture.

- ☐ 12 + 12
- ☐ 6 + 6
- ☐ It is double 6.
- ☐ Double it to make 12.

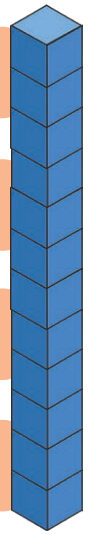

Finish the doubles.

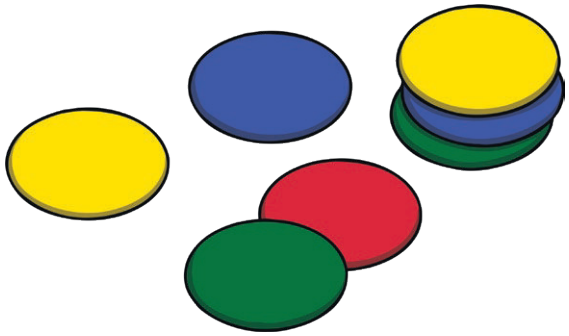

1 → 2

2 → ☐

3 → ☐

4 → ☐

5 → ☐

What is the pattern?

How many more can you find?

twinkl.com

Double Decker School Bus Ride

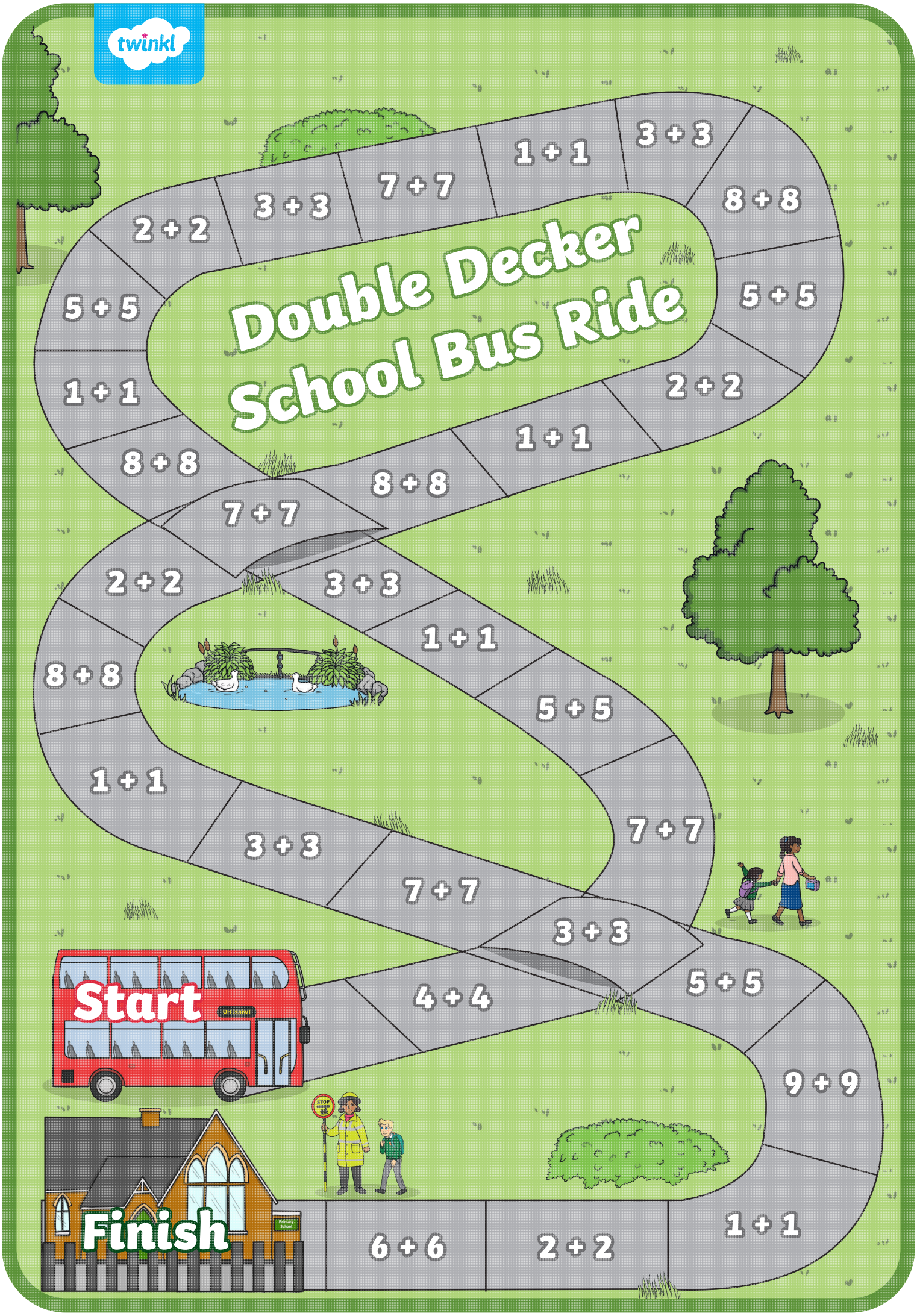

Rules for Online Internet Safety

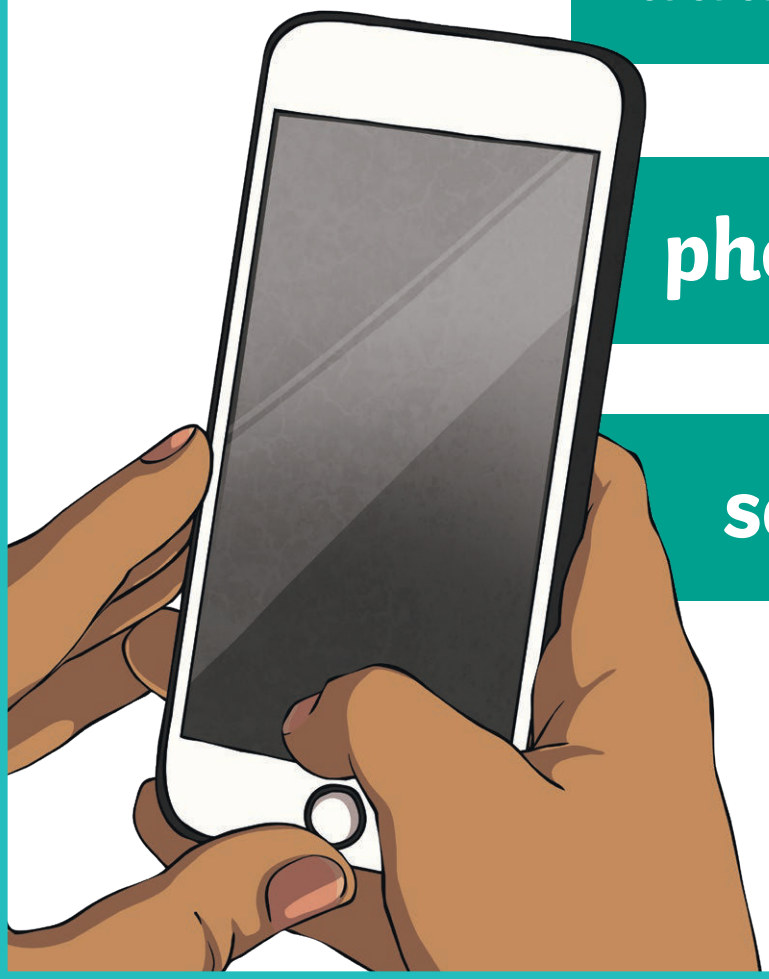

Never give out any personal information such as

- your full name,
- address,
- phone numbers or
- school name.

twinkl

Rules for Online Internet Safety

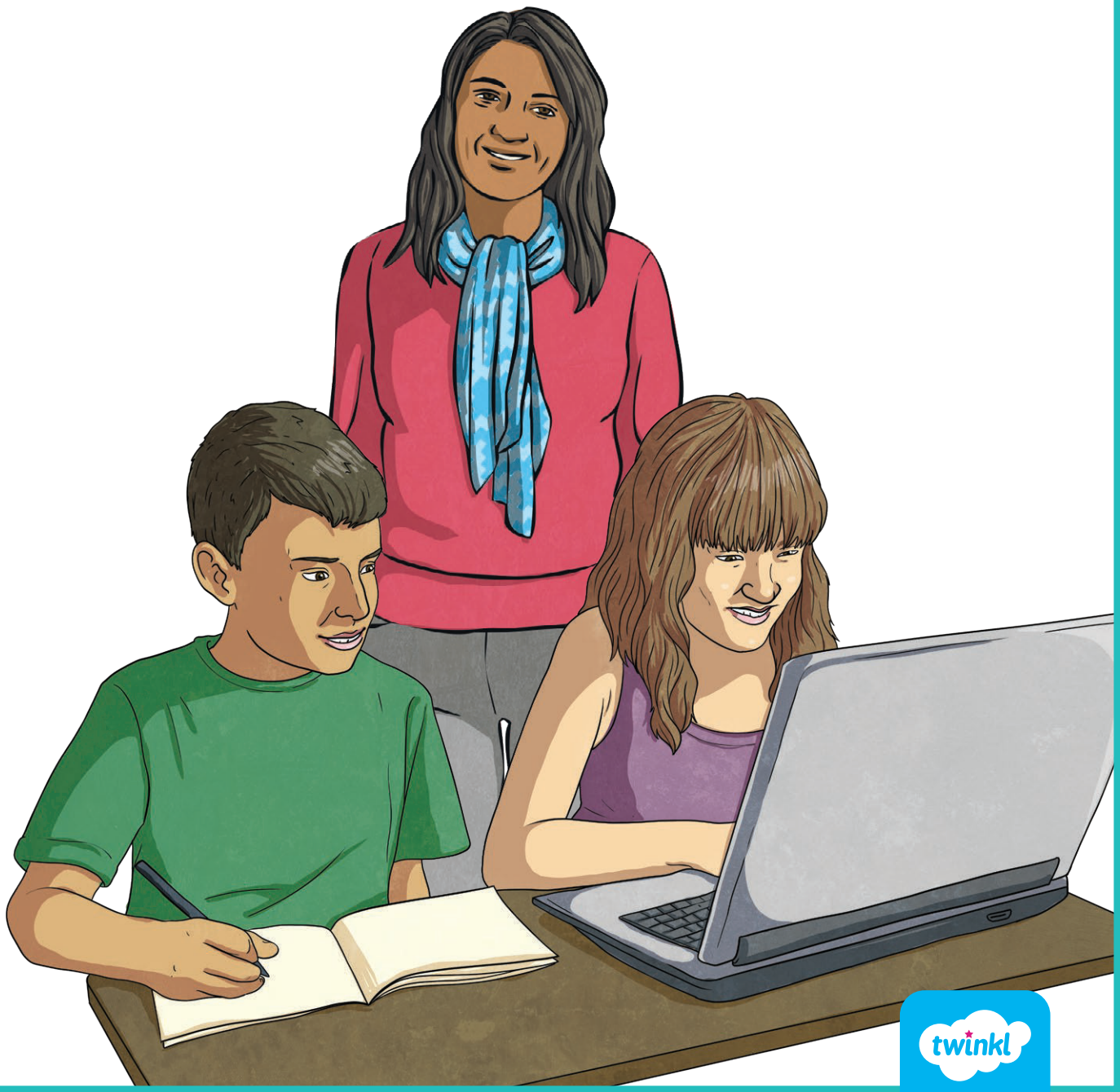

Only use a computer when an adult is nearby.

Rules for Online Internet Safety

Tell an adult straight away if you come across anything that upsets you or makes you feel uncomfortable.

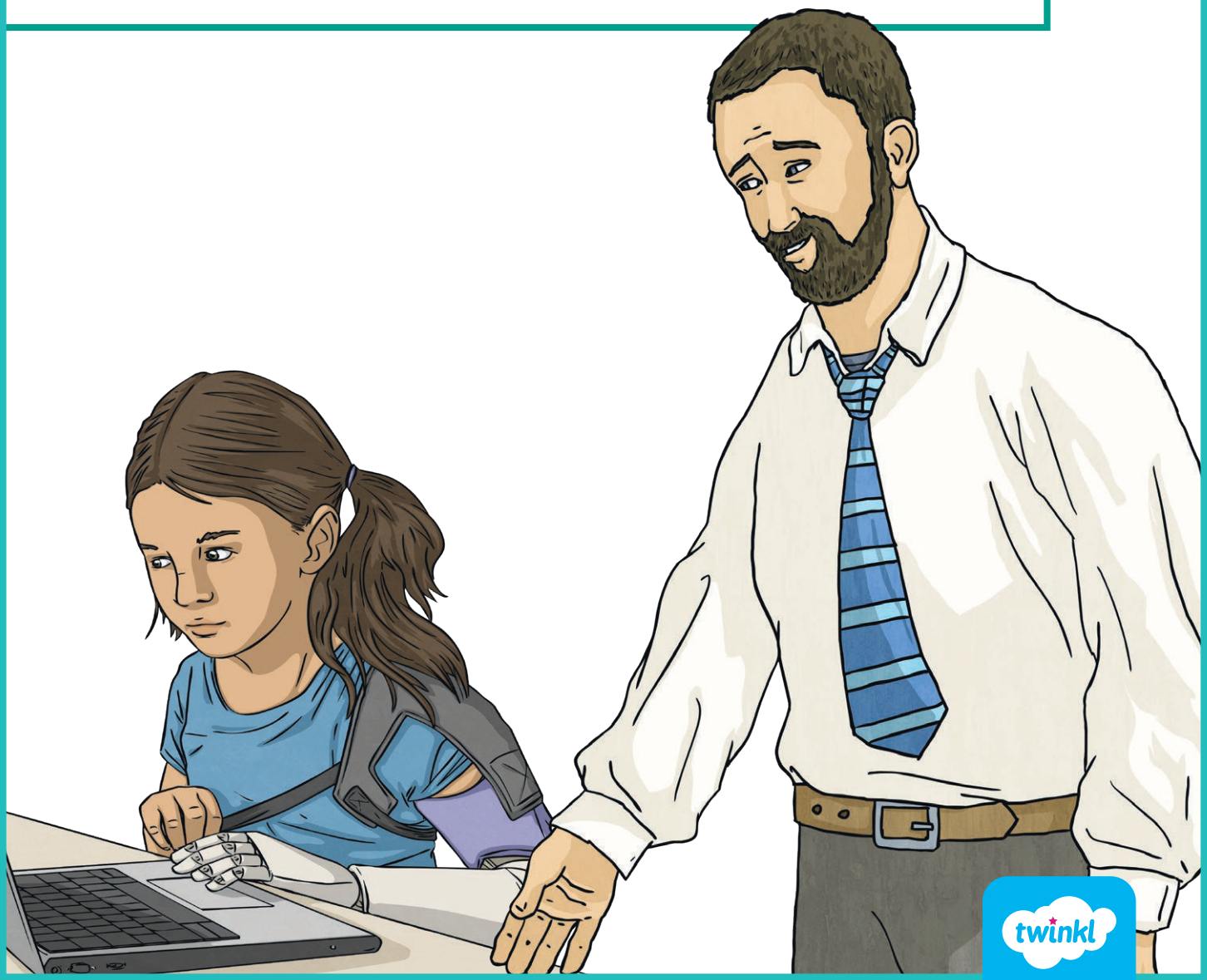

Rules for Online Internet Safety

Never send a picture of yourself to a person that you don't know or haven't met.

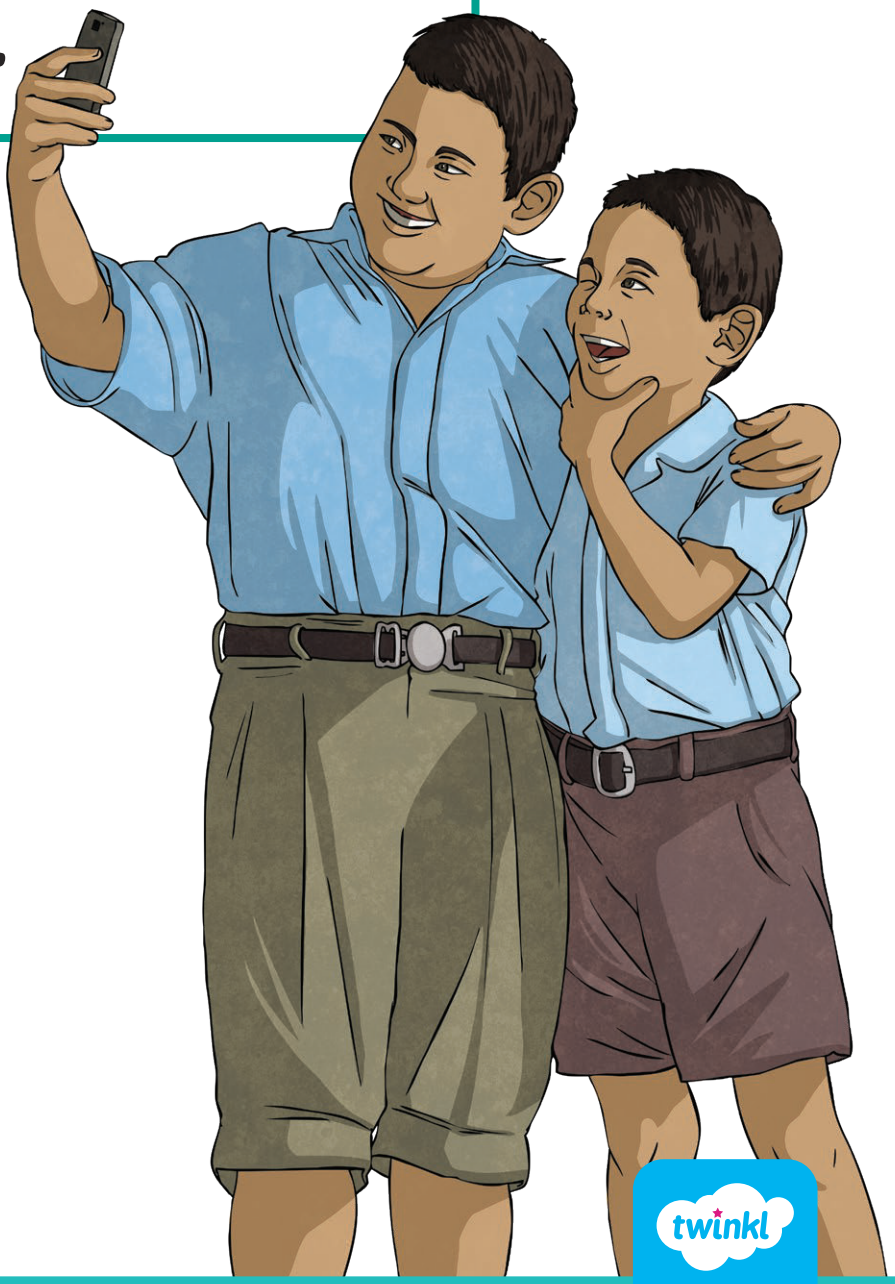

Rules for Online Internet Safety

Never arrange to meet someone whom you have met through the Internet, even if you think you know them well or they seem really nice.

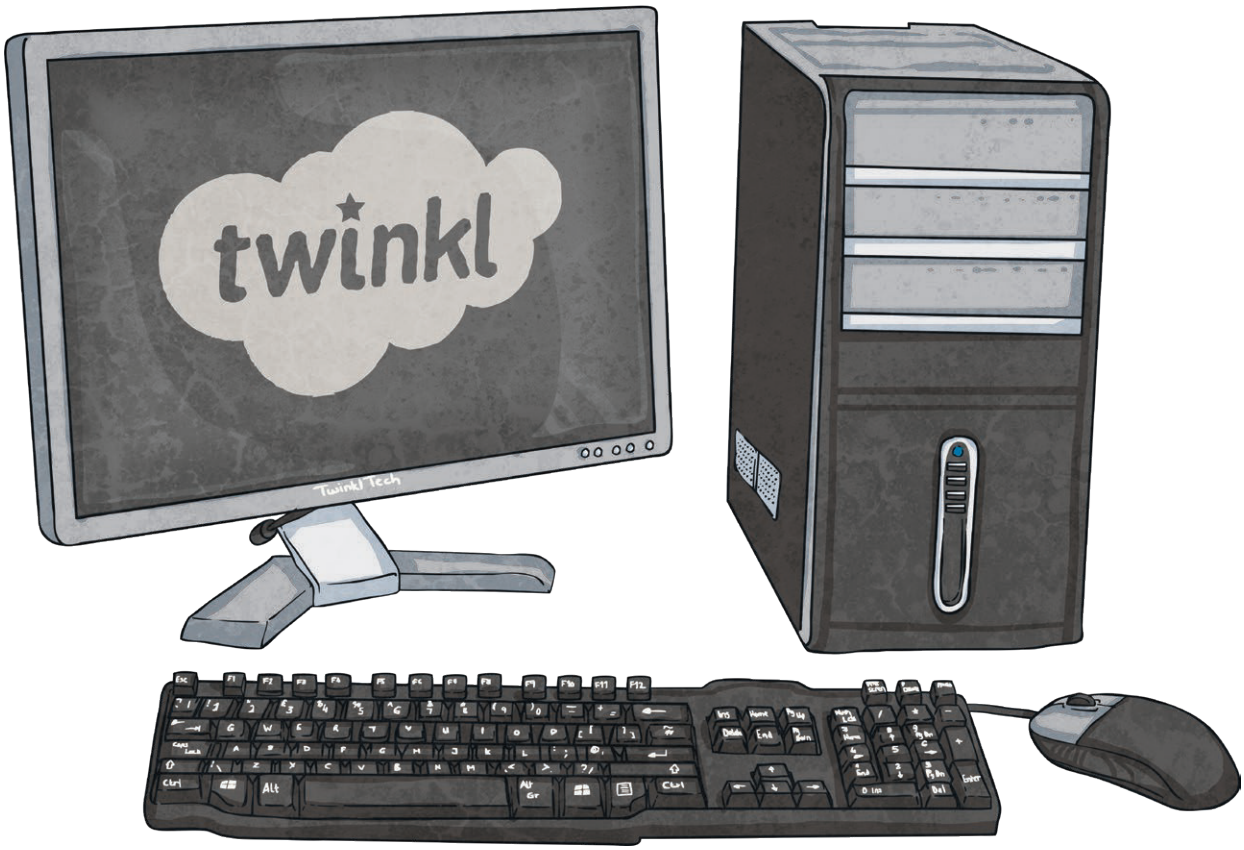

Rules for Online Internet Safety

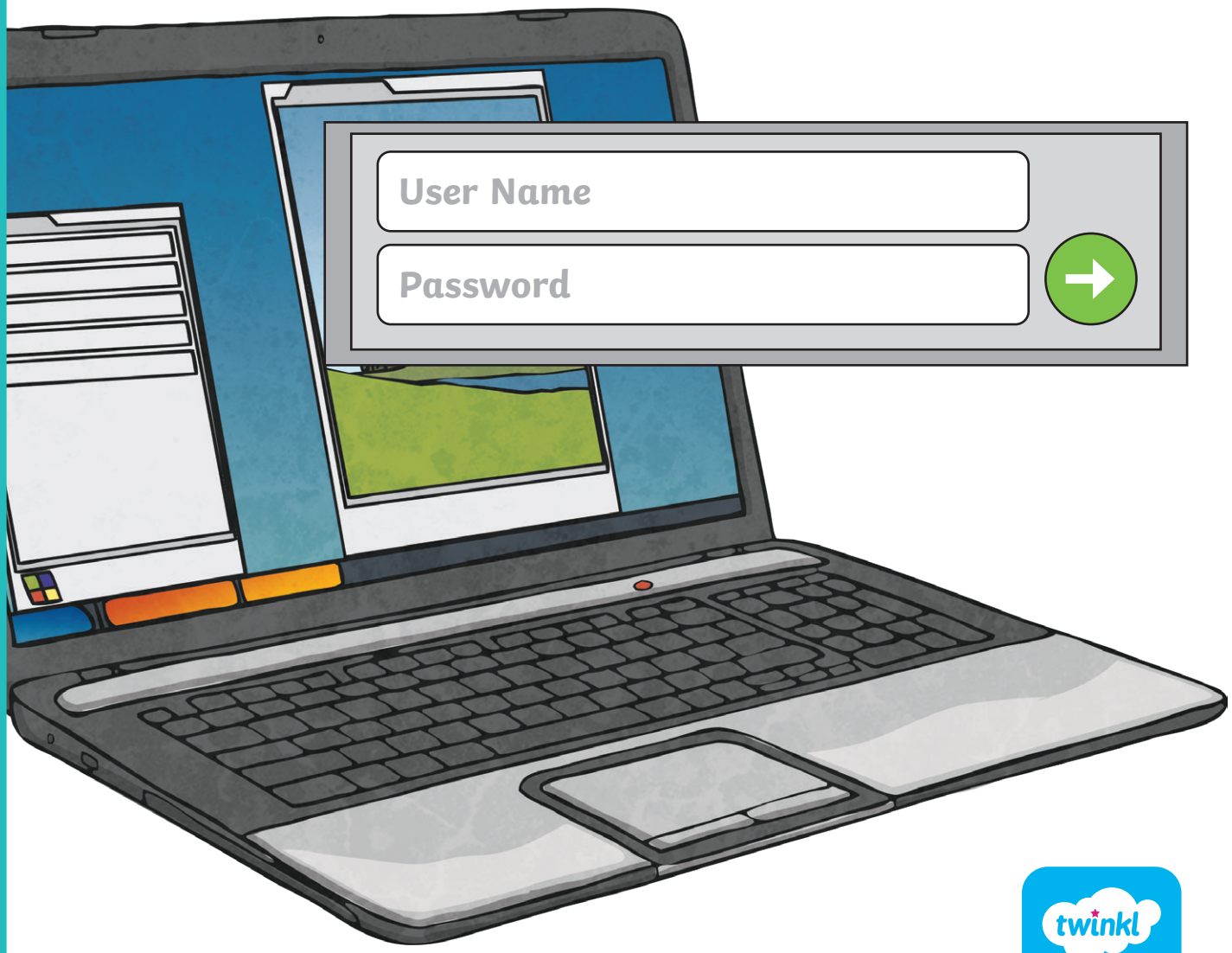

Never give out your password to anyone (even your best friends) other than your parents.

twinkl

Rules for Online Internet Safety

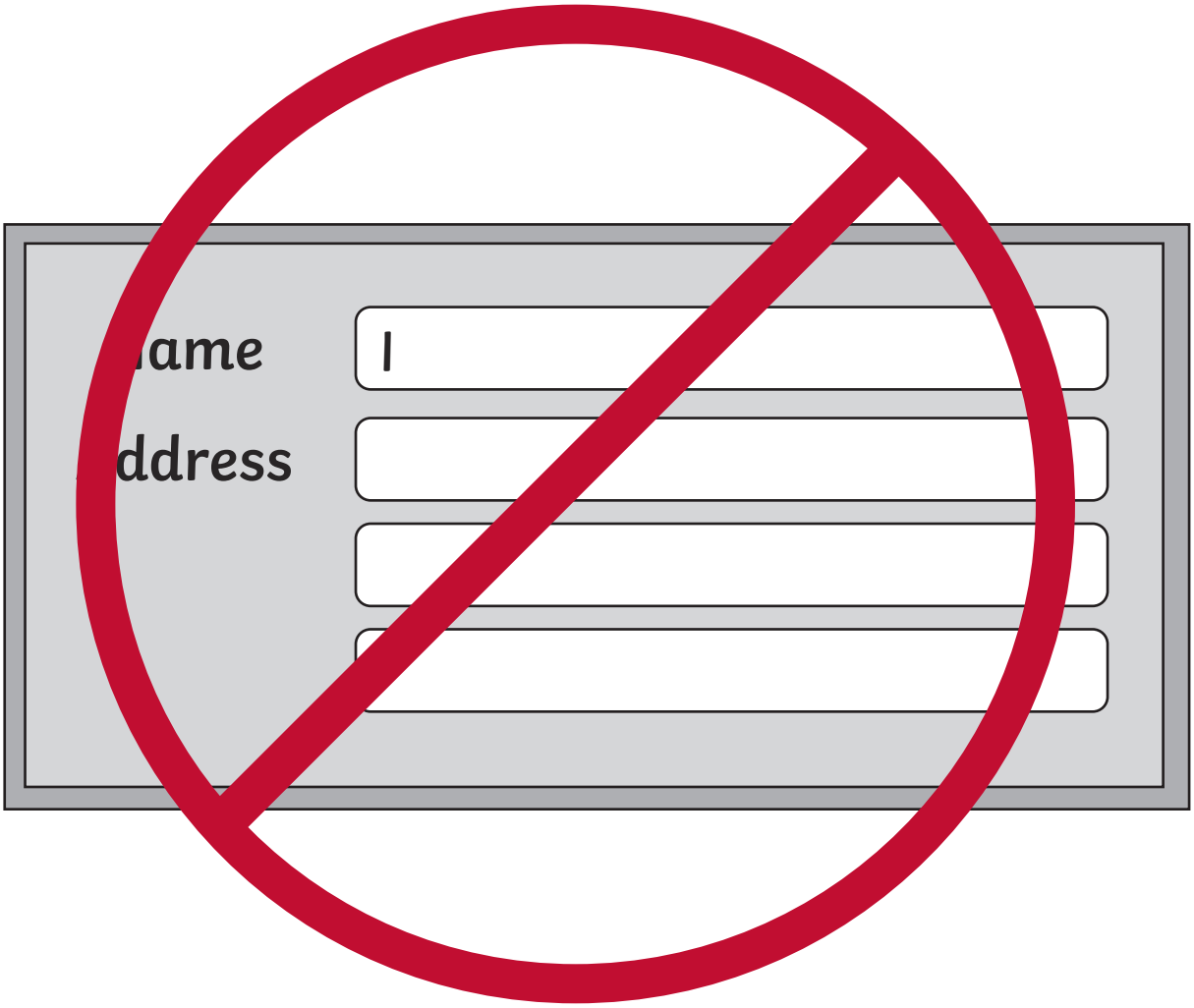

Don't fill out forms online without asking an adult first.

Rules for Online Internet Safety

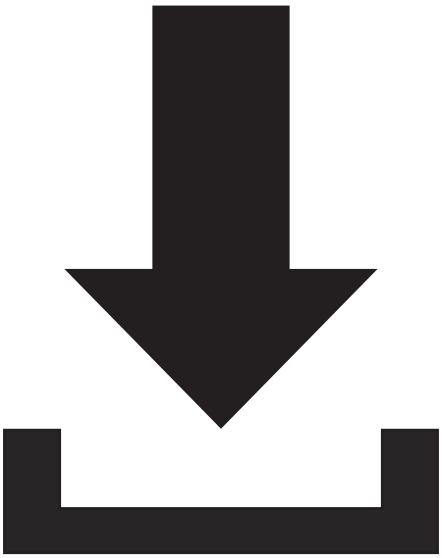

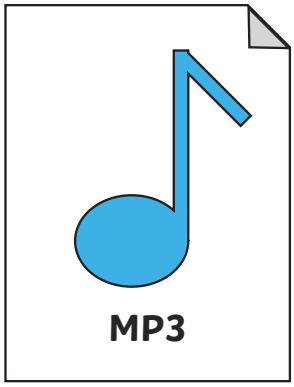

Check with an adult before downloading anything as it could damage the computer.

Sample file.mp3

twinkl

Ladybird Doubles to 20

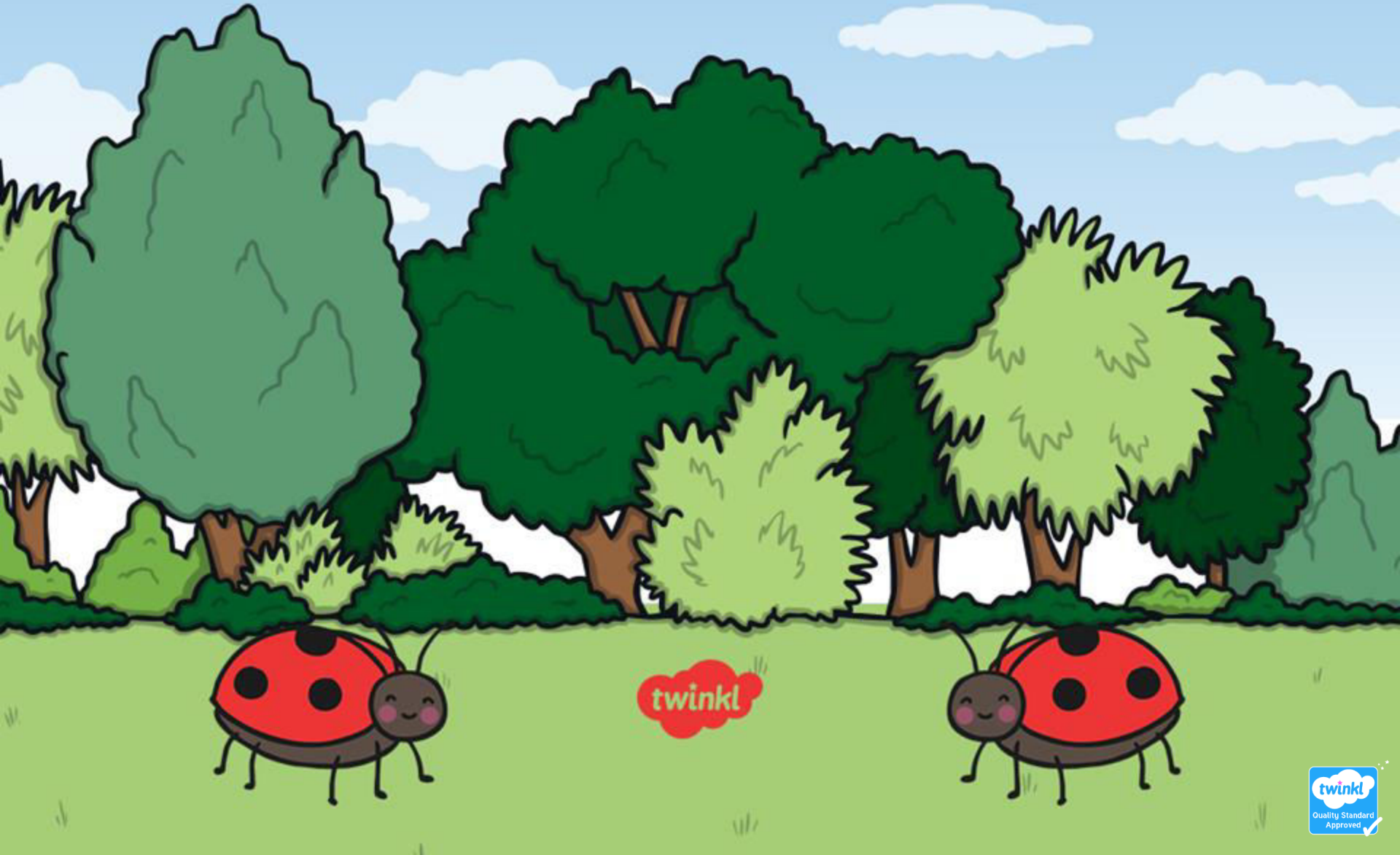

twinkl
Quality Standard
Approved

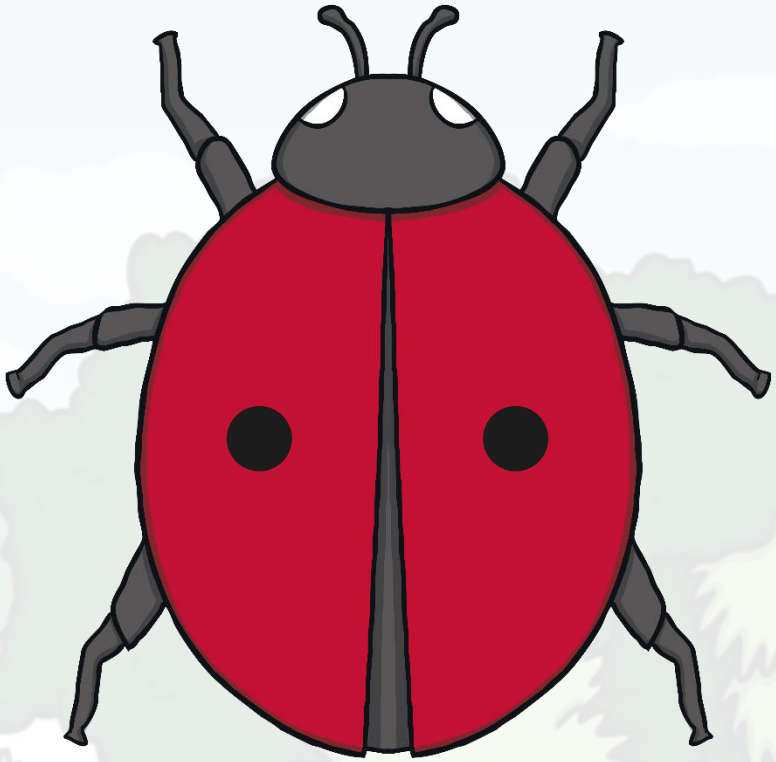

1 + 1 = 2

twinkl.com

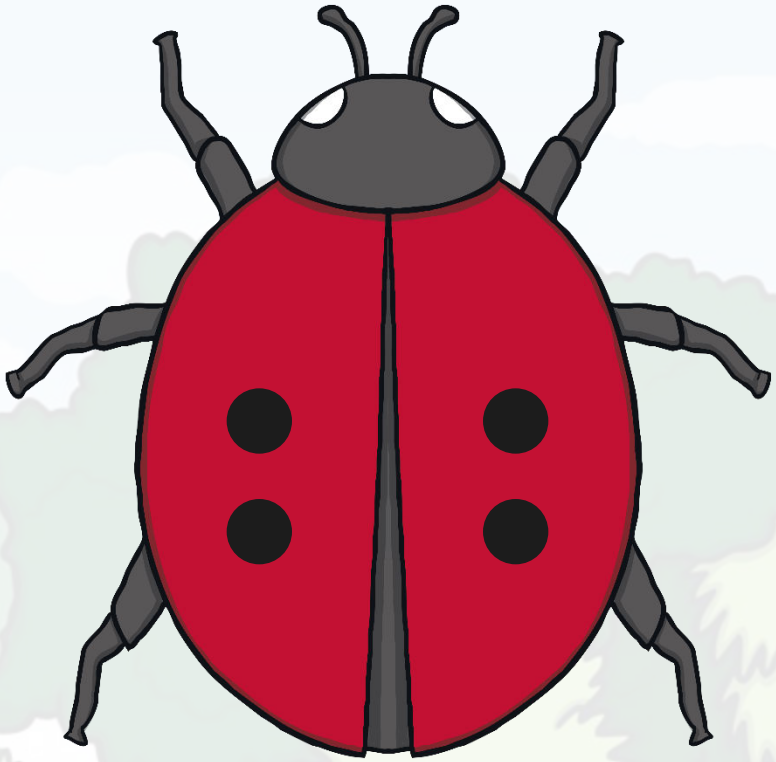

2 + 2 = 4

twinkl.com

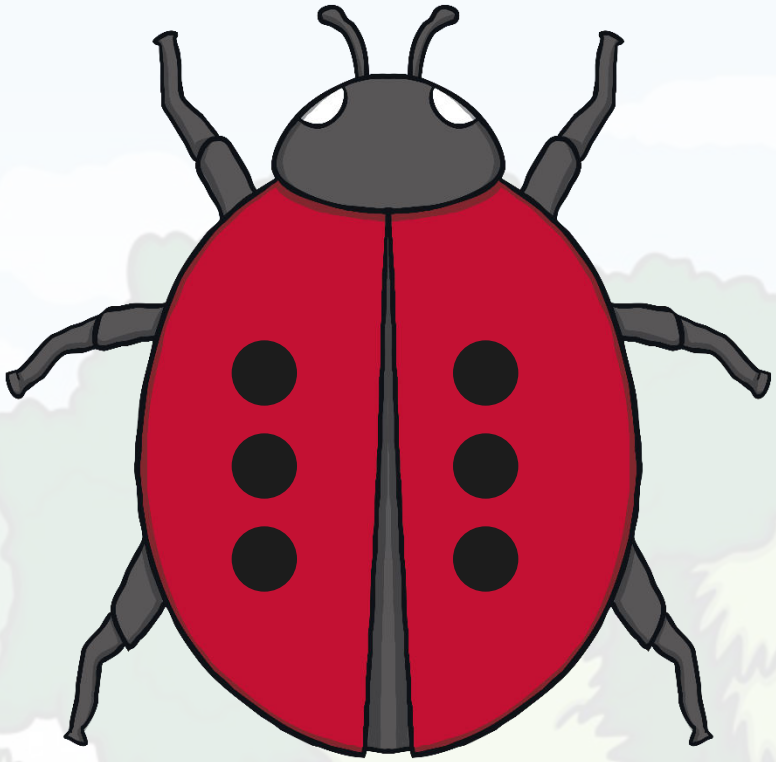

3 + 3 = 6

twinkl.com

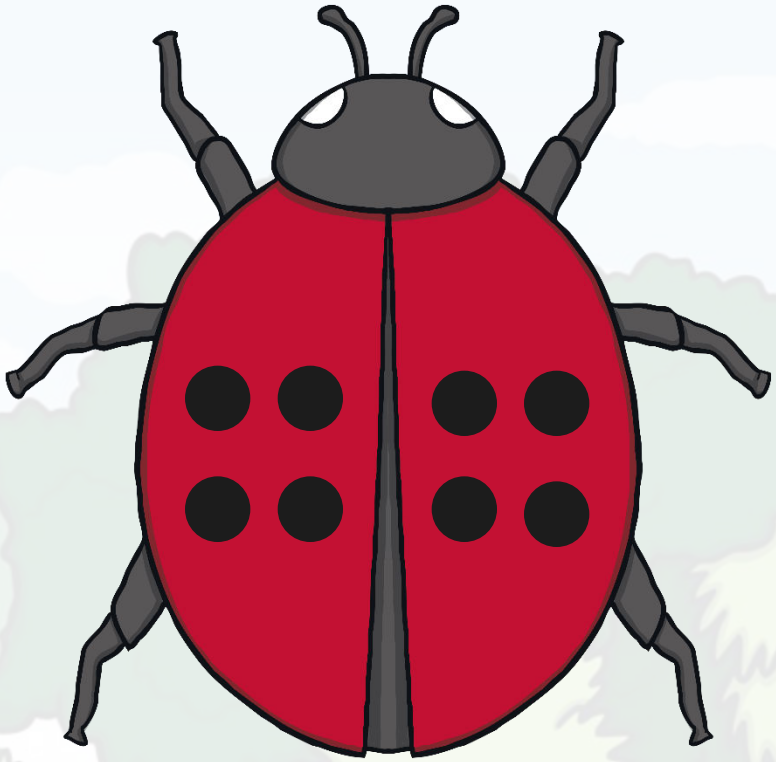

4 + 4 = 8

twinkl.com

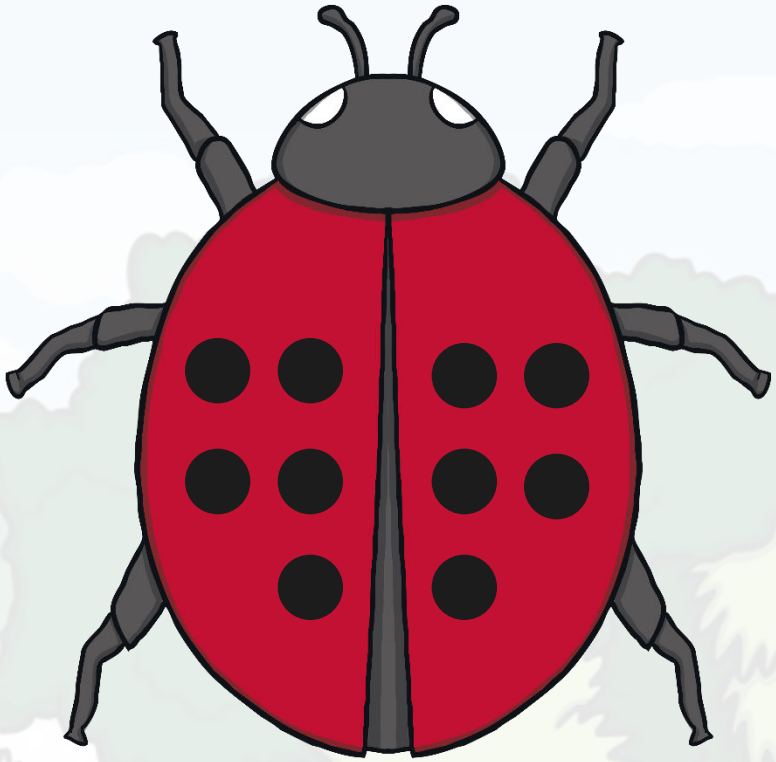

5 + 5 = 10

twinkl.com

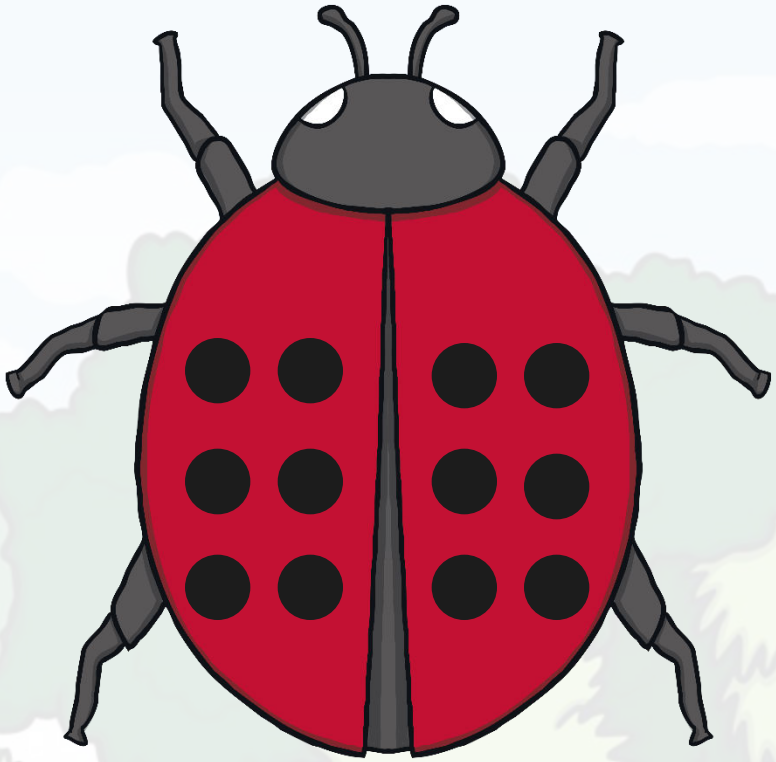

6 + 6 = 12

twinkl.com

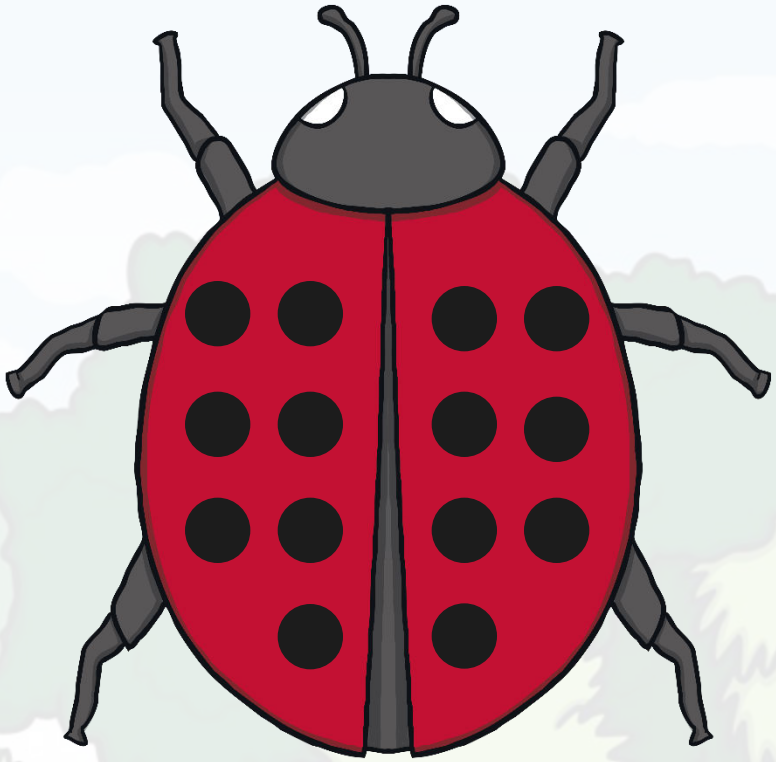

7 + 7 = 14

twinkl.com

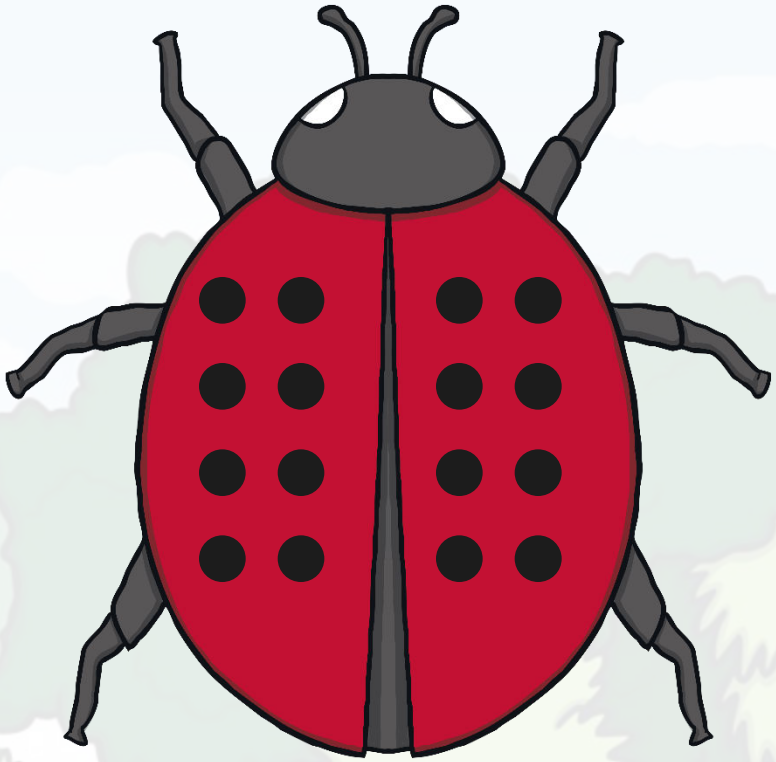

8 + 8 = 16

twinkl.com

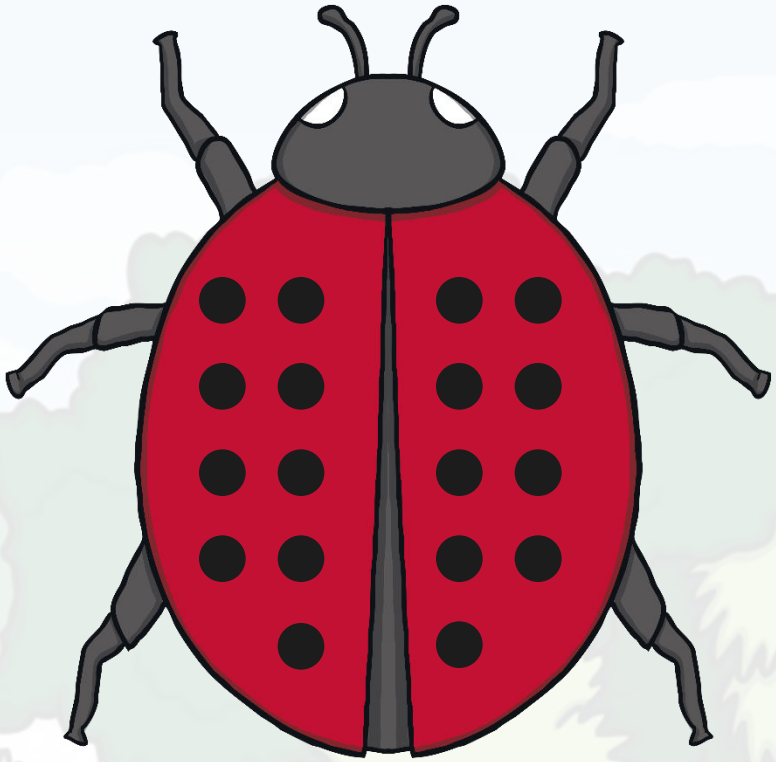

9 + 9 = 18

twinkl.com

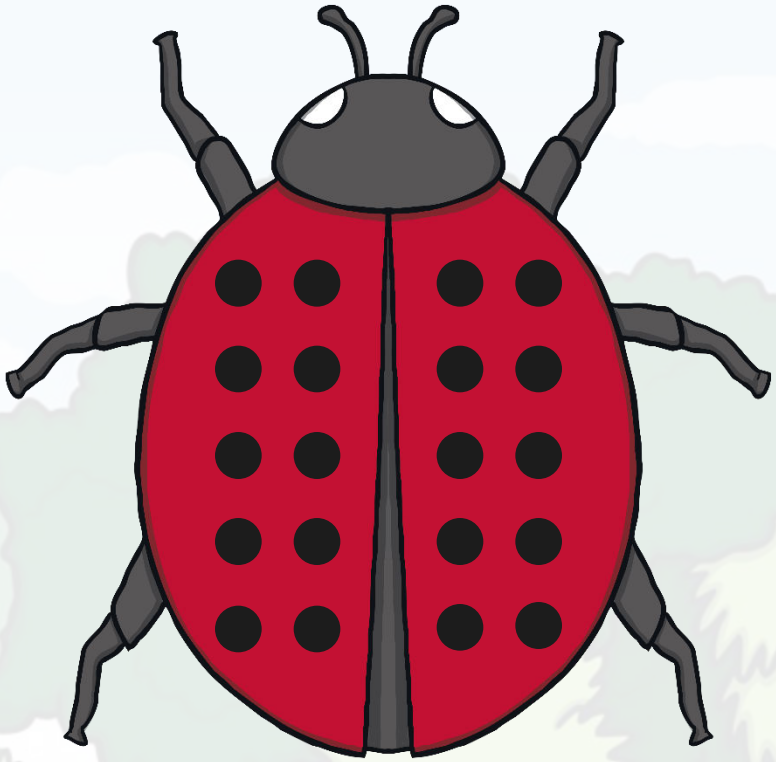

10 + 10 = 20

twinkl.com

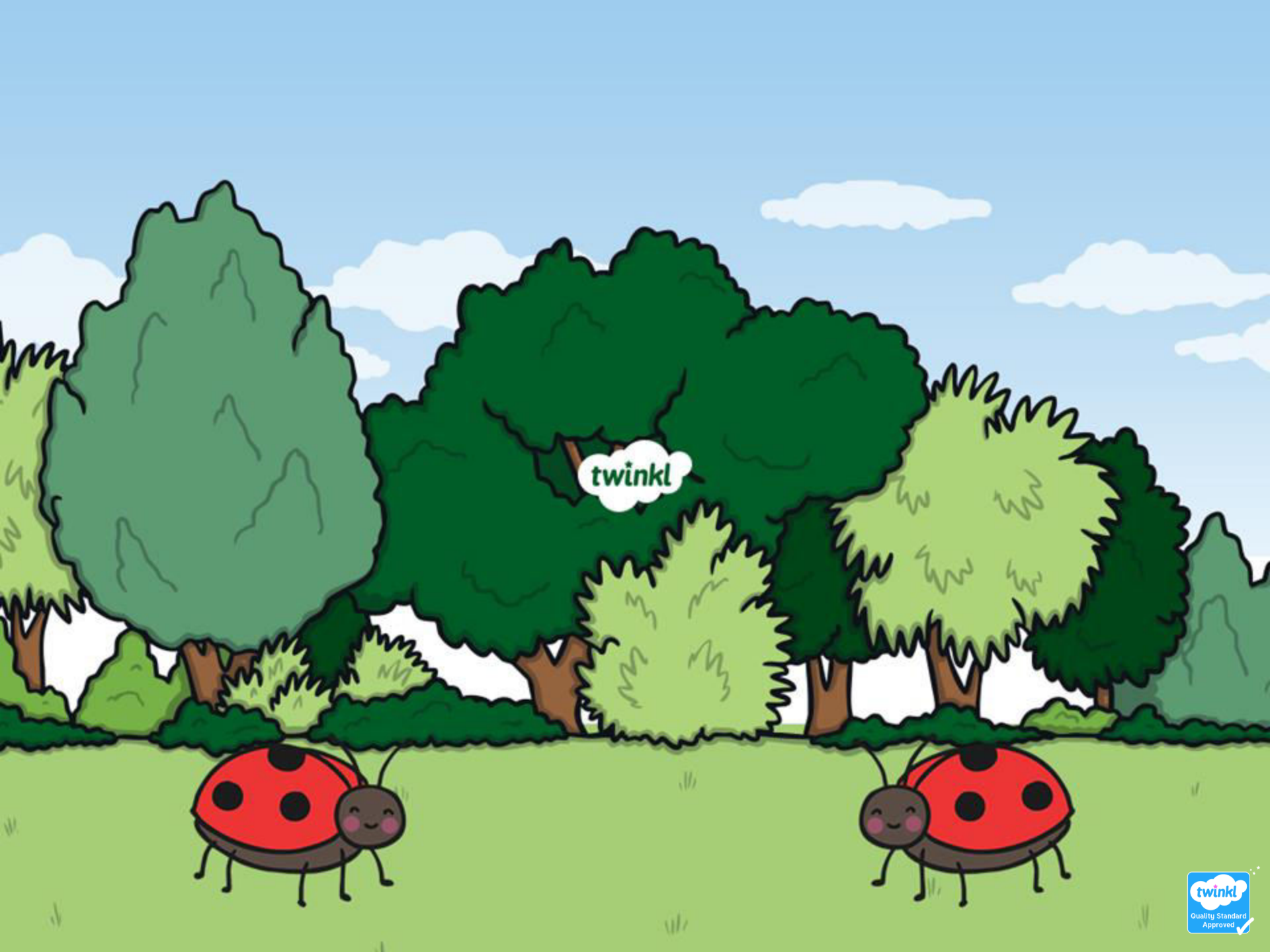
twinkl
twinkl
Quality Standard
Approved

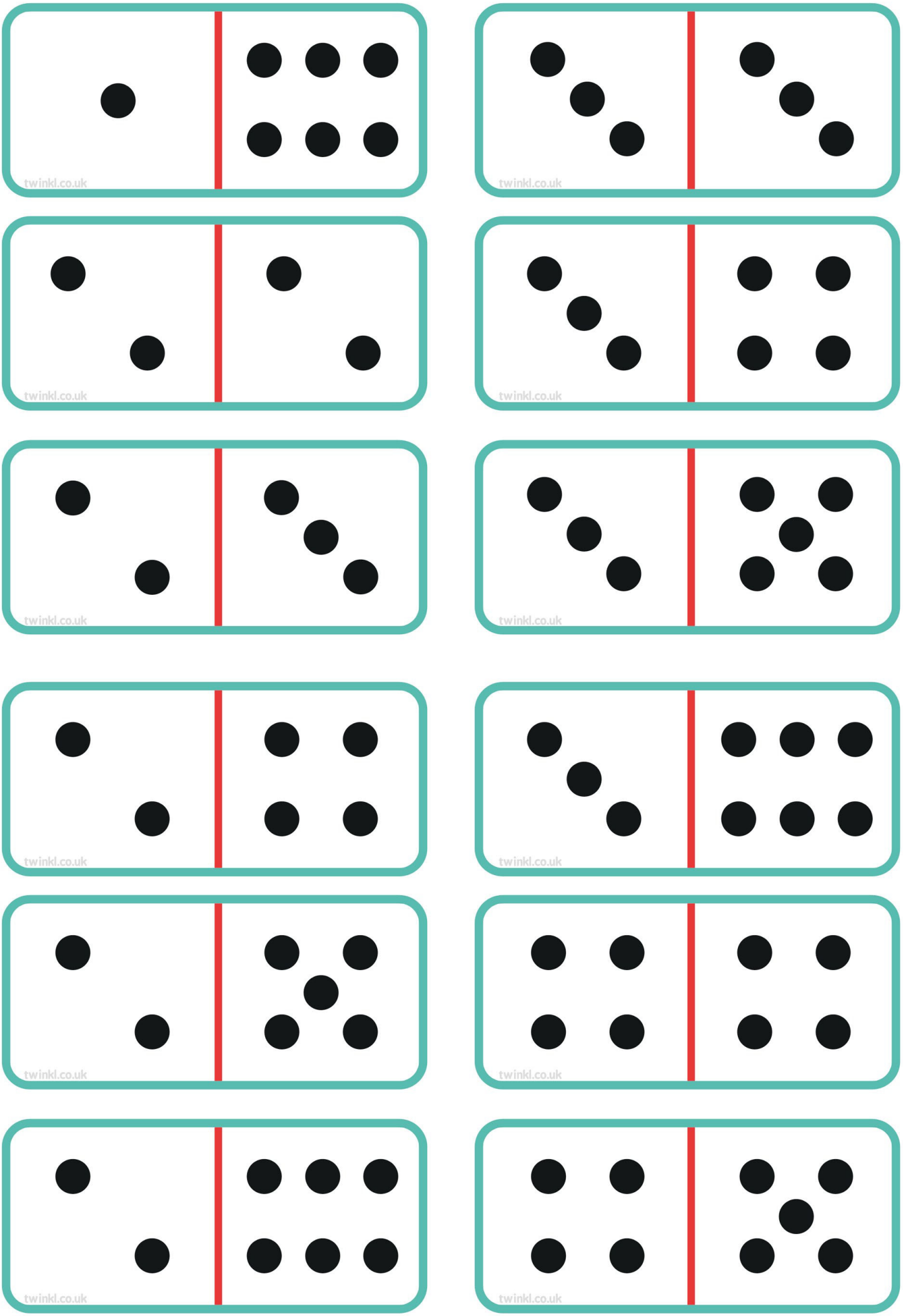
twinkl.co.uk

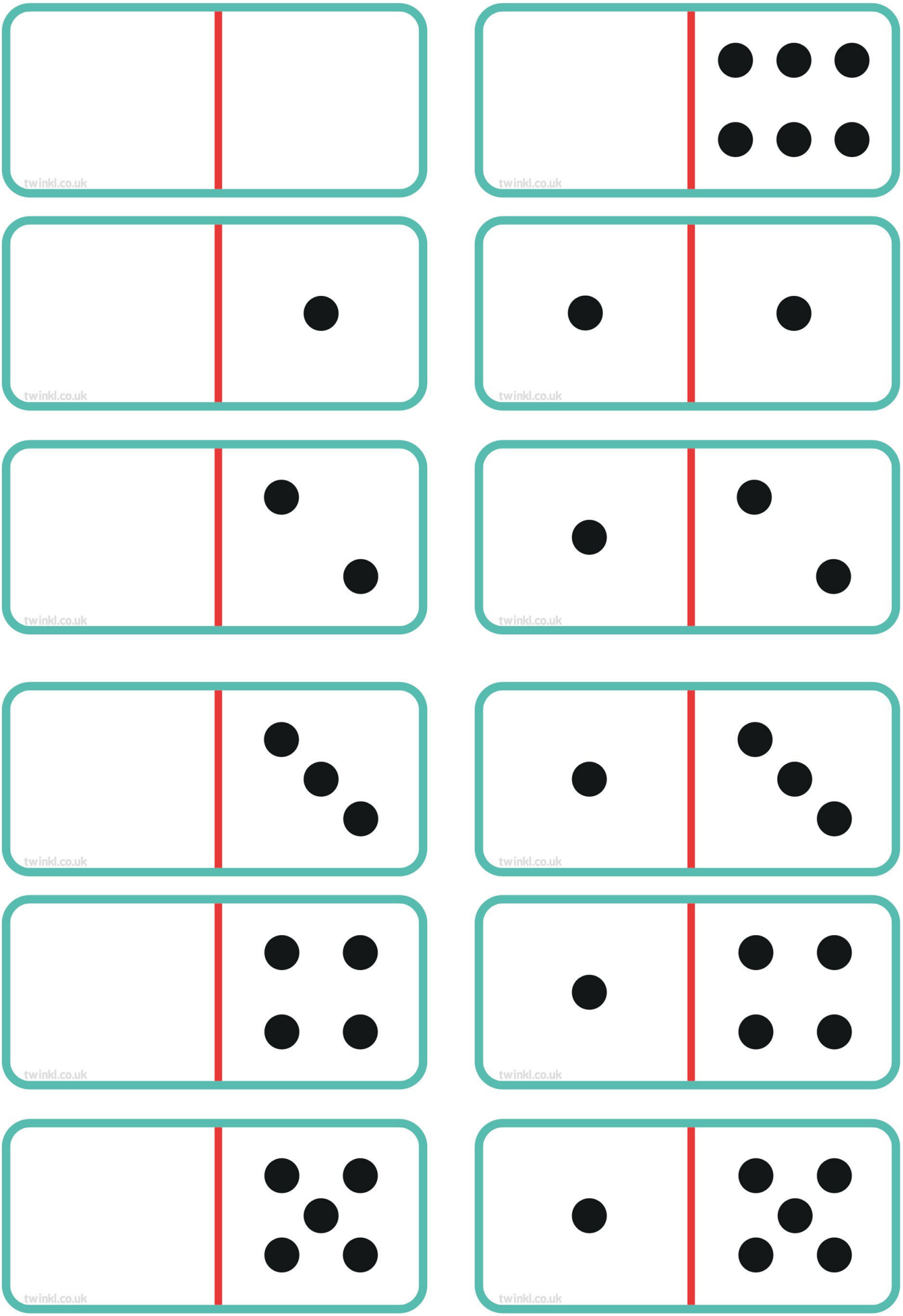
twinkl.co.uk

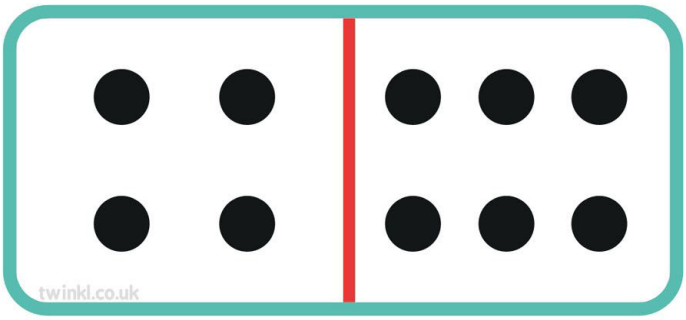
twinkl.co.uk

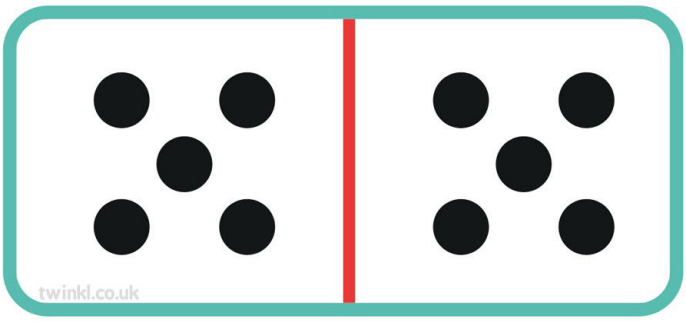
twinkl.co.uk

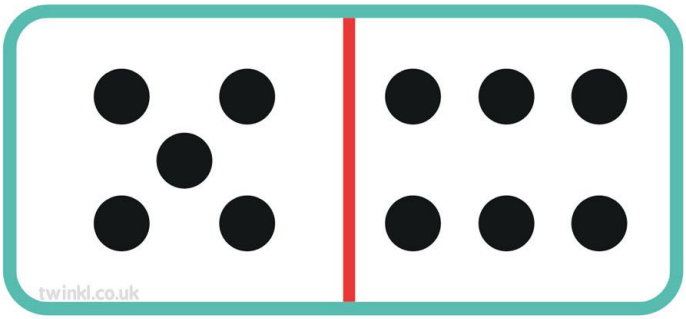
twinkl.co.uk

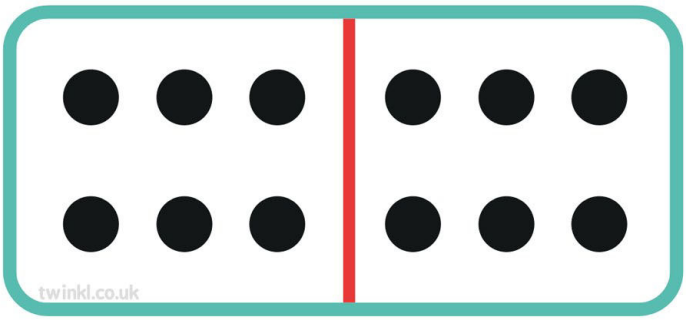
twinkl.co.uk

Number Shape Doubles within 10

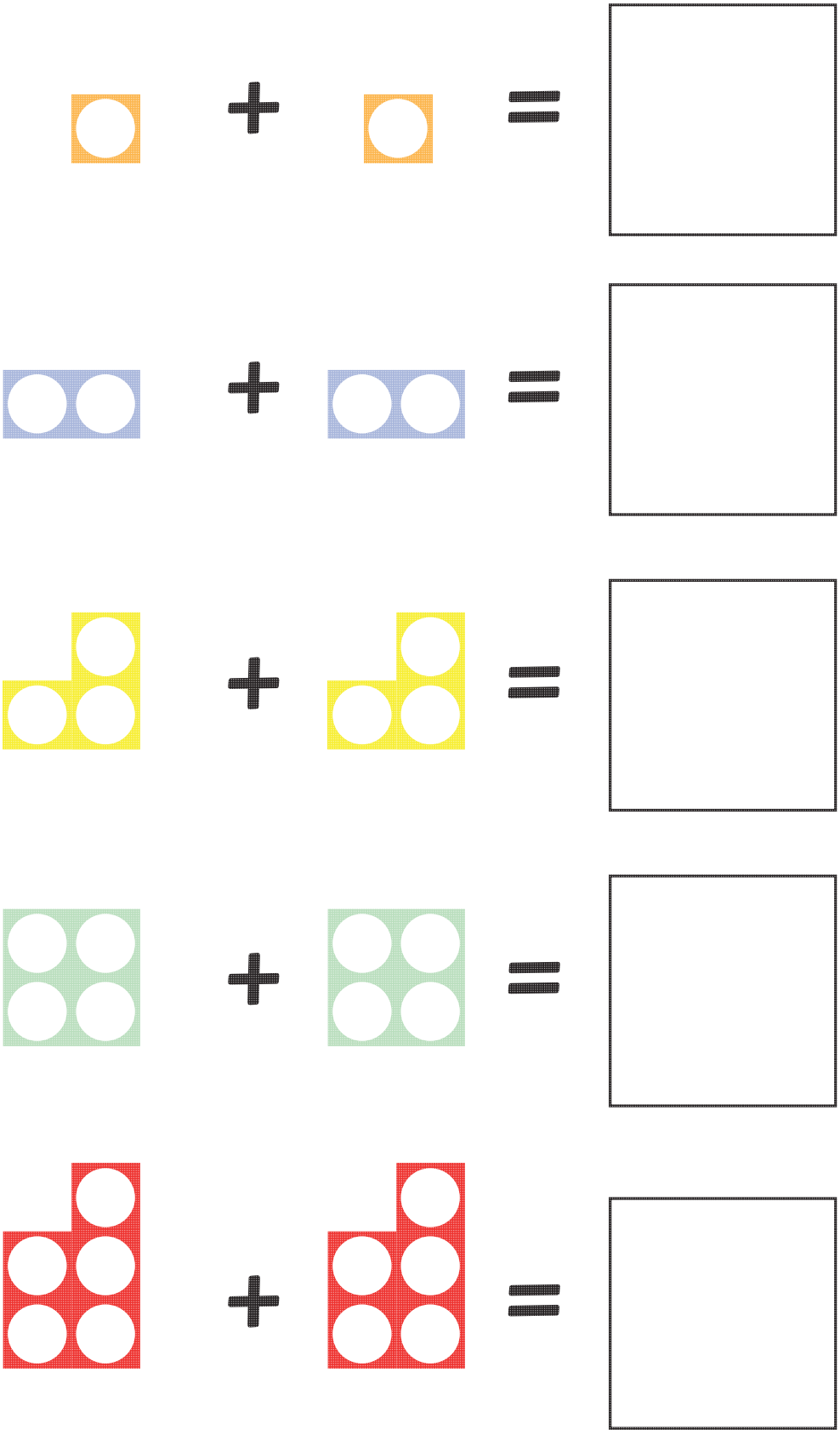

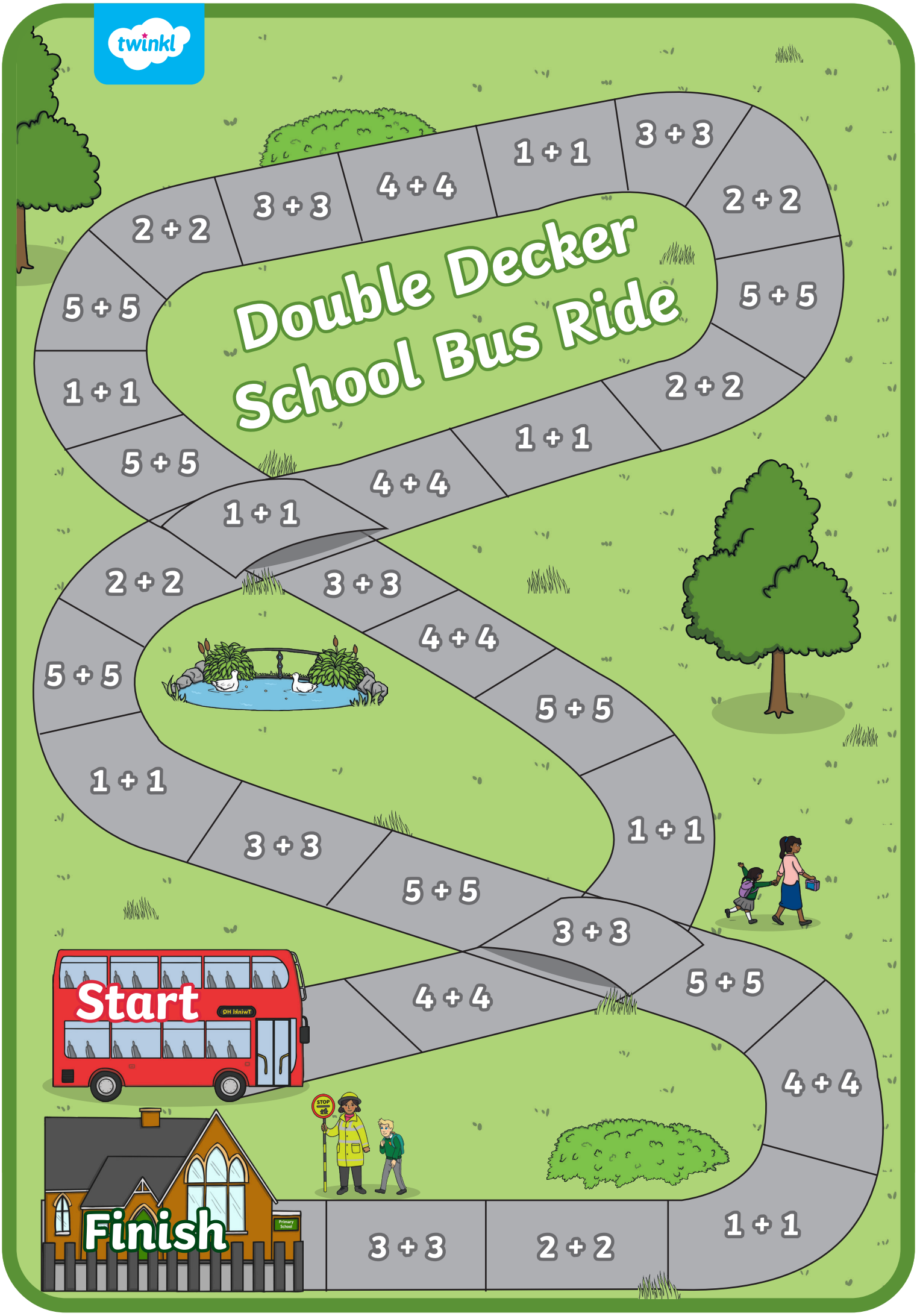

Use the number shapes to work out the answers to each doubling question.

Double Decker School Bus Ride
Start
Finish
1 + 1
3 + 3
2 + 2
5 + 5
4 + 4